★ Recognise quarter to and quarter past

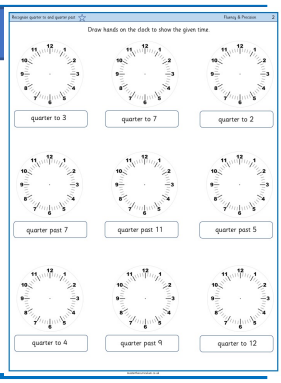

Children continue to work with quarter to and quarter past. They draw the clock hands on clocks to show the given time.
Children on this sheet have a row of quarter to to practise and consolidate, and then a row of quarter past to practise and consolidate, before moving on to a mixed row.

masterthecurriculum.co.uk

★★ Recognise quarter to and quarter past

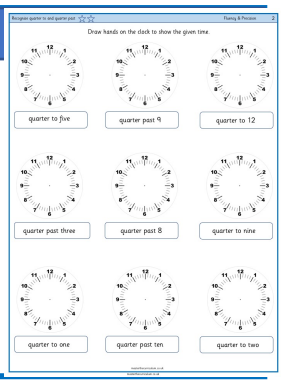

Children continue to work with quarter to and quarter past. They draw the clock hands on clocks to show the given time.
Children on this sheet have a mix of quarter to and quarter past to draw.

masterthecurriculum.co.uk

★★★ Recognise quarter to and quarter past

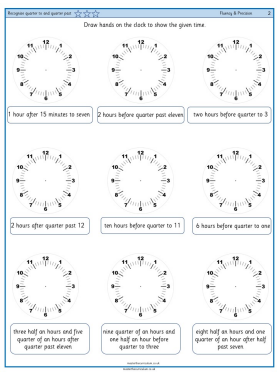

Children continue to work with quarter to and quarter past. They draw the clock hands on clocks to show the given time.
Children on this sheet are given a time and then need to work out the time after minutes and hours are added.

masterthecurriculum.co.uk

Reasoning & Problem Solving

Recognise quarter to and quarter past

Children continue to demonstrate their understanding of time by answering reasoning tasks.

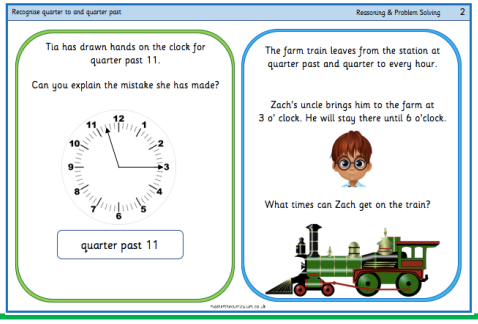

Draw hands on the clock to show the given time.

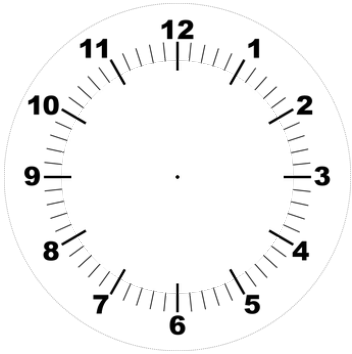

quarter to 3

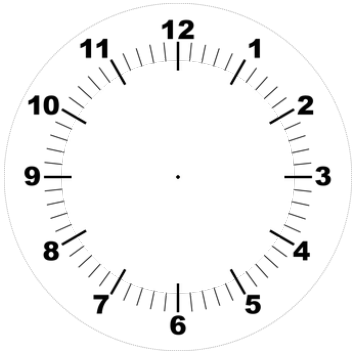

quarter to 7

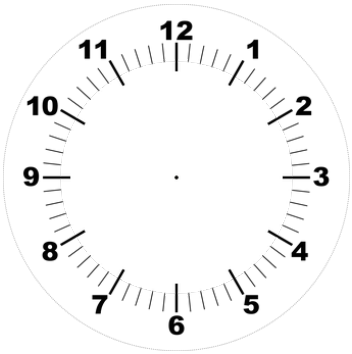

quarter to 2

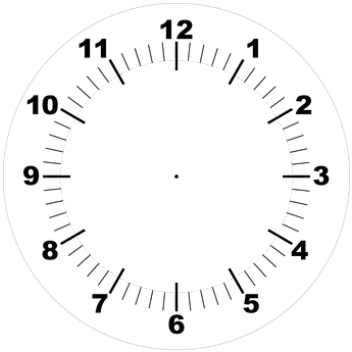

quarter past 7

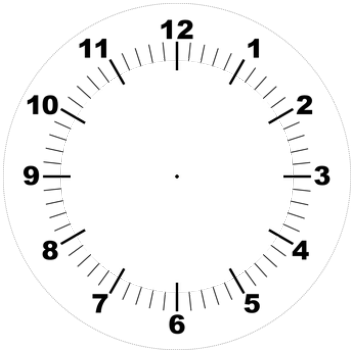

quarter past 11

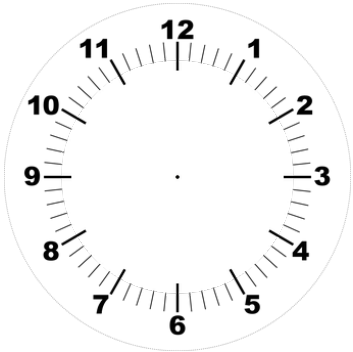

quarter past 5

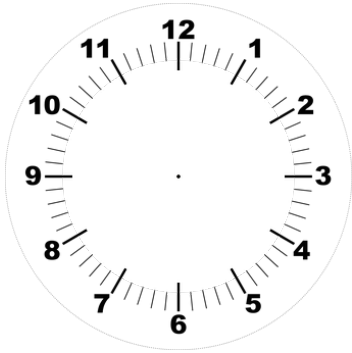

quarter to 4

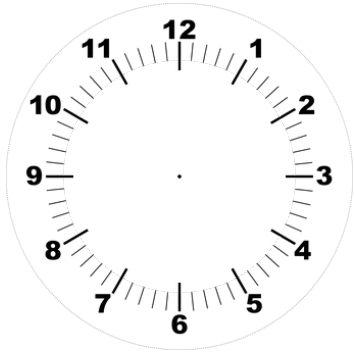

quarter past 9

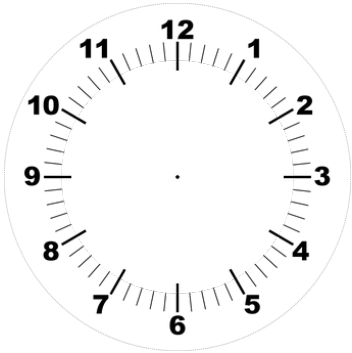

quarter to 12

Draw hands on the clock to show the given time.

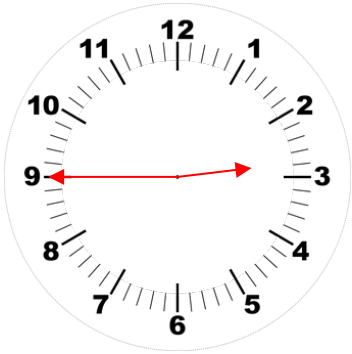

quarter to 3

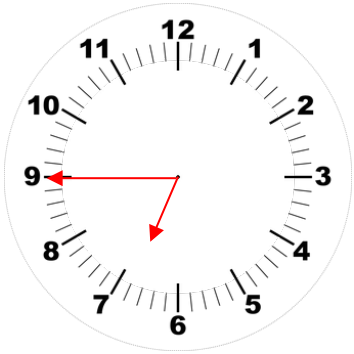

quarter to 7

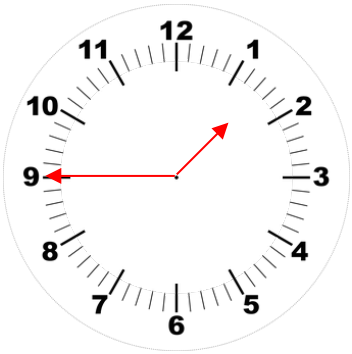

quarter to 2

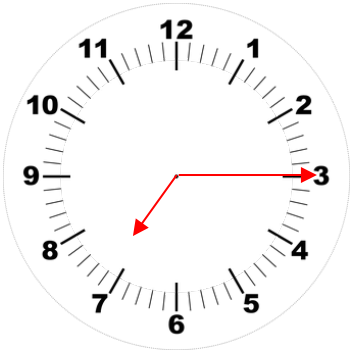

quarter past 7

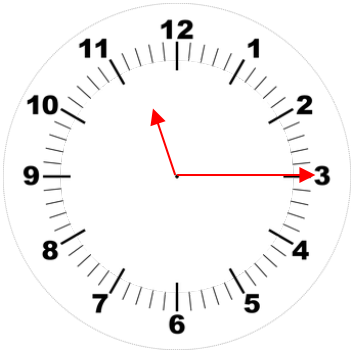

quarter past 11

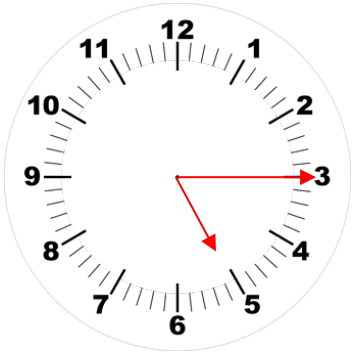

quarter past 5

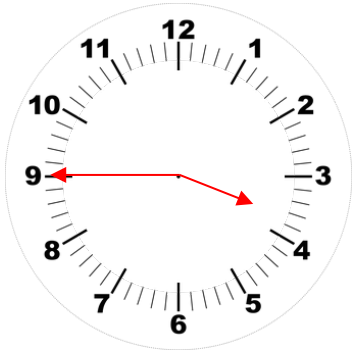

quarter to 4

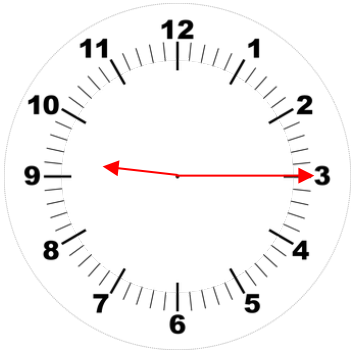

quarter past 9

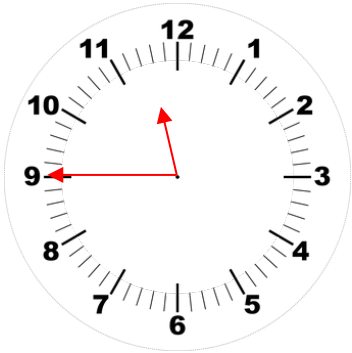

quarter to 12

Draw hands on the clock to show the given time.

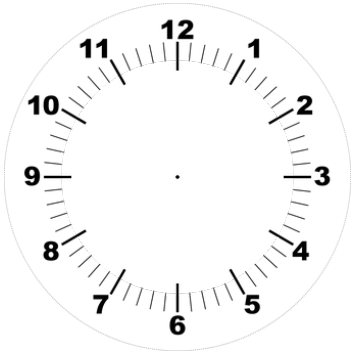

quarter to 3 o' clock

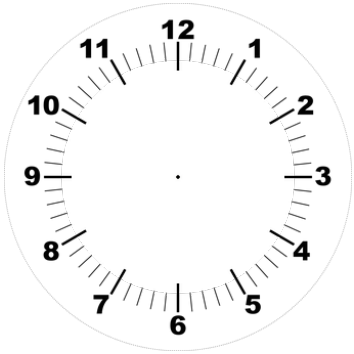

quarter to 7 o' clock

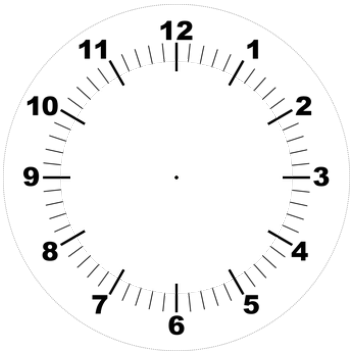

quarter to 2 o' clock

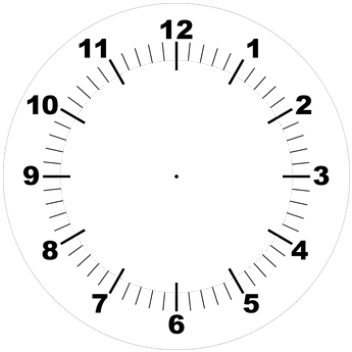

quarter past 7 o'clock

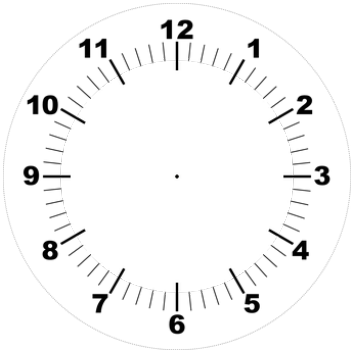

quarter past 11 o'clock

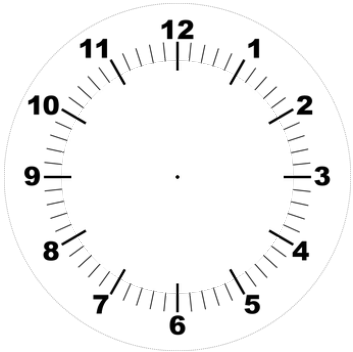

quarter past 5 o'clock

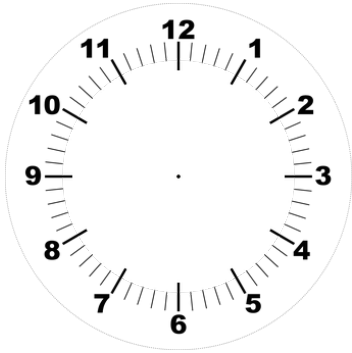

quarter to 4 o'clock

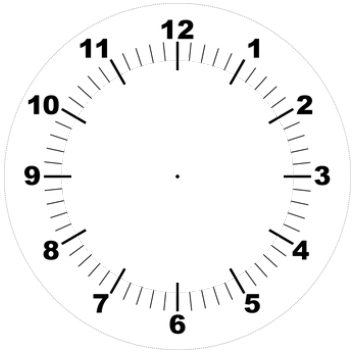

quarter past 9 o'clock

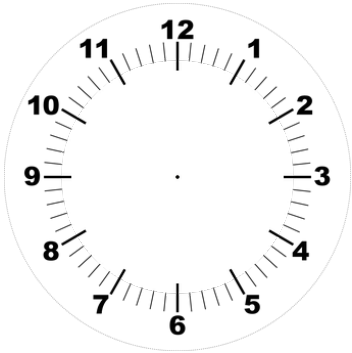

quarter to 12 o'clock

Draw hands on the clock to show the given time.

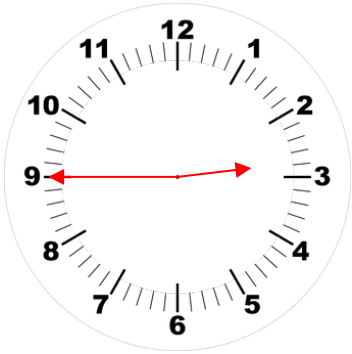

quarter to 3 o' clock

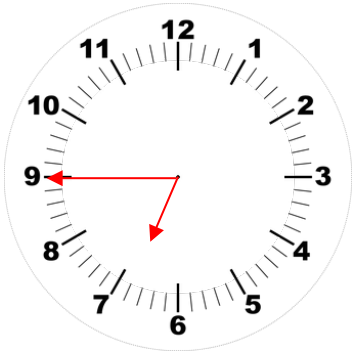

quarter to 7 o' clock

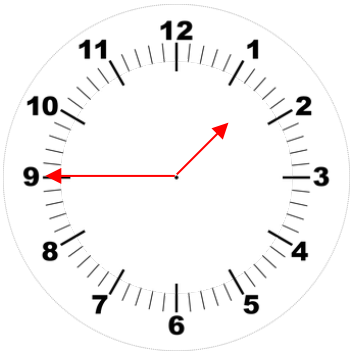

quarter to 2 o' clock

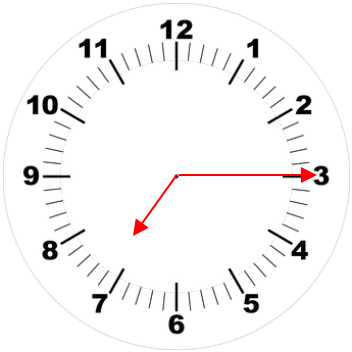

quarter past 7 o'clock

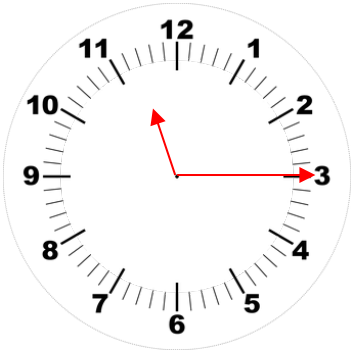

quarter past 11 o'clock

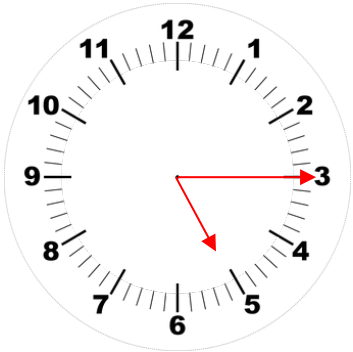

quarter past 5 o'clock

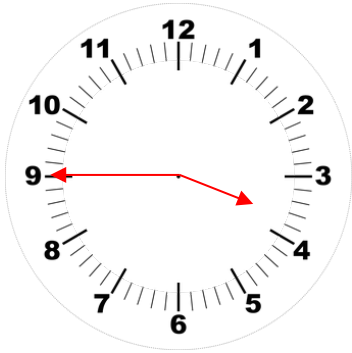

quarter to 4 o'clock

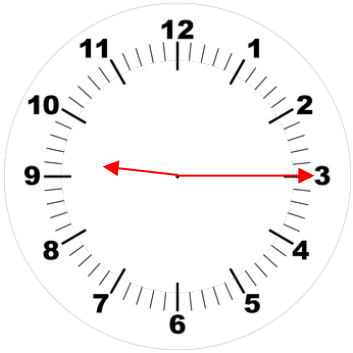

quarter past 9 o'clock

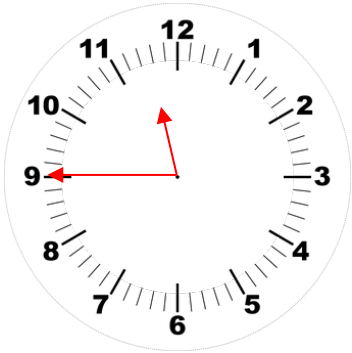

quarter to 12 o'clock

masterthecurriculum.co.uk

Draw hands on the clock to show the given time.

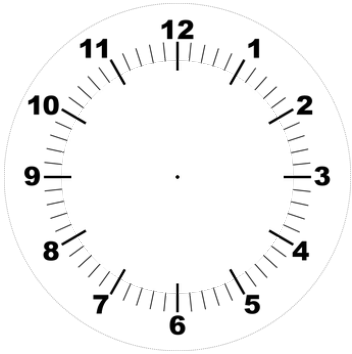

quarter to five

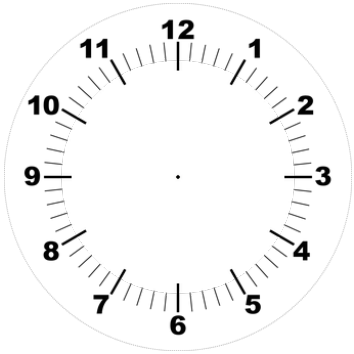

quarter past 9

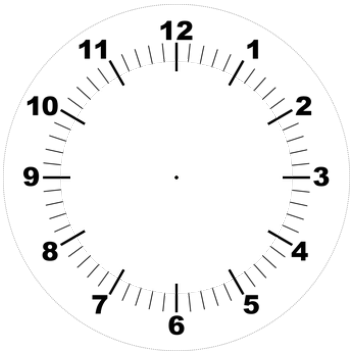

quarter to 12

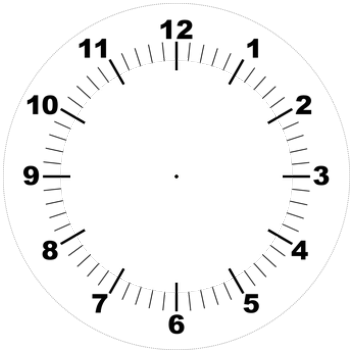

quarter past three

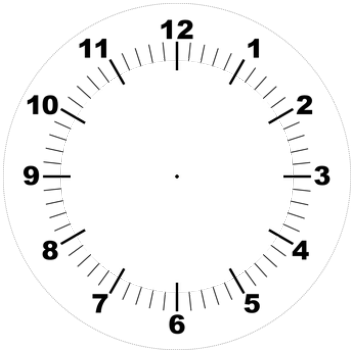

quarter past 8

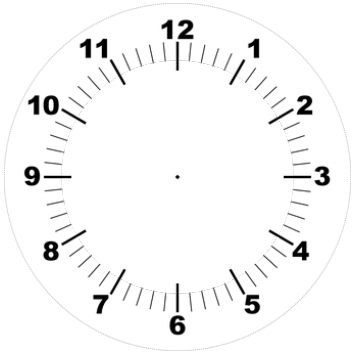

quarter to nine

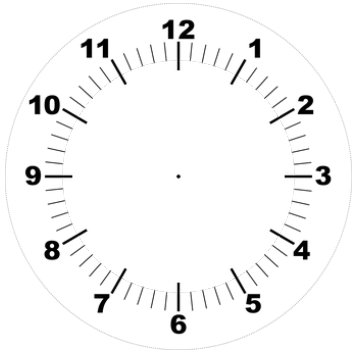

quarter to one

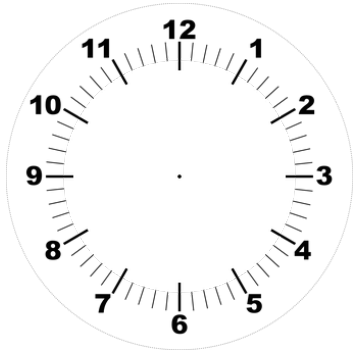

quarter past ten

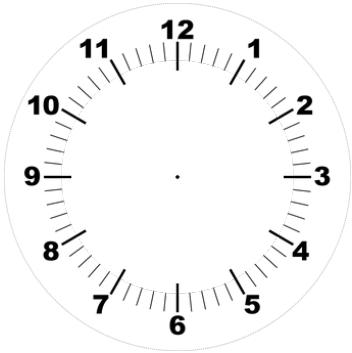

quarter to two

masterthecurriculum.co.uk

Draw hands on the clock to show the given time.

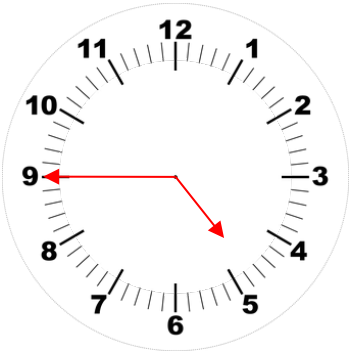

quarter to five

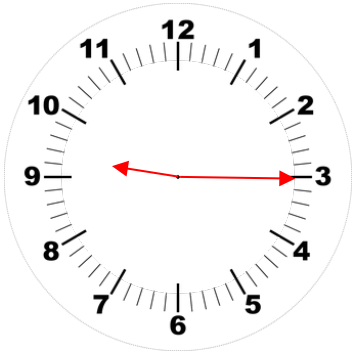

quarter past 9

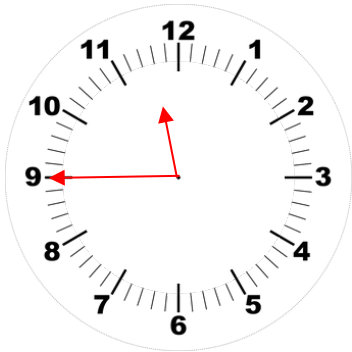

quarter to 12

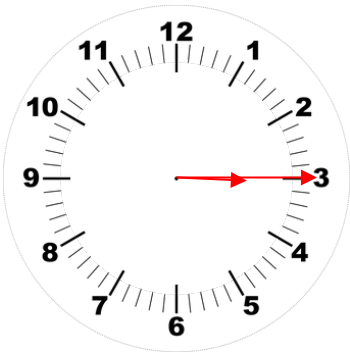

quarter past three

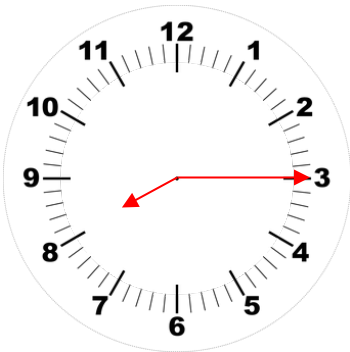

quarter past 8

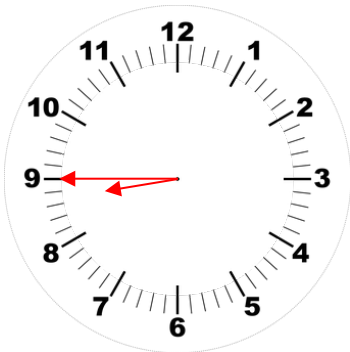

quarter to nine

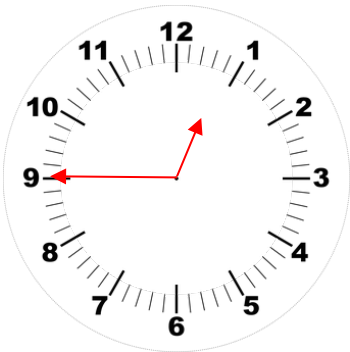

quarter to one

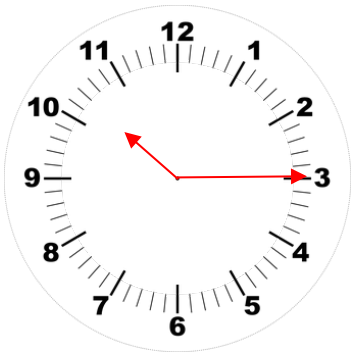

quarter past ten

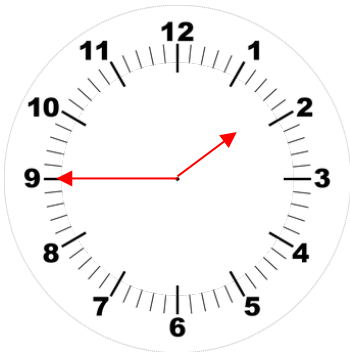

quarter to two

masterthecurriculum.co.uk

Draw hands on the clock to show the given time.

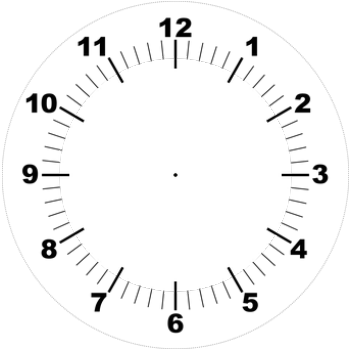

quarter to five o' clock

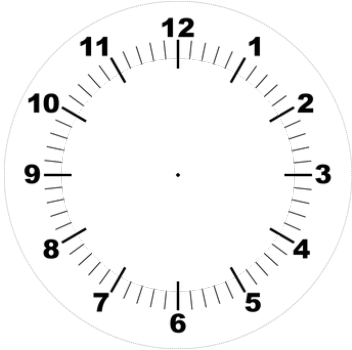

quarter past 9 o' clock

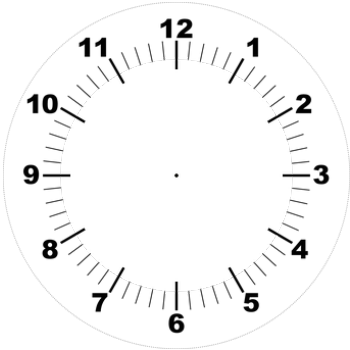

quarter to 12 o' clock

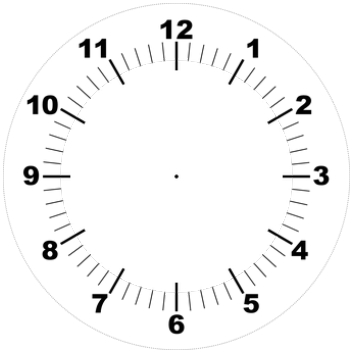

quarter past three o'clock

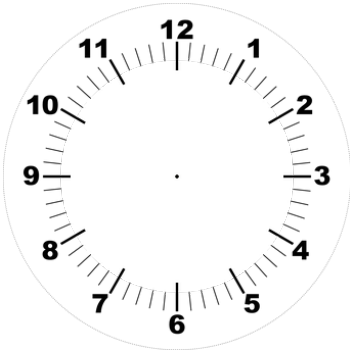

quarter past 8 o'clock

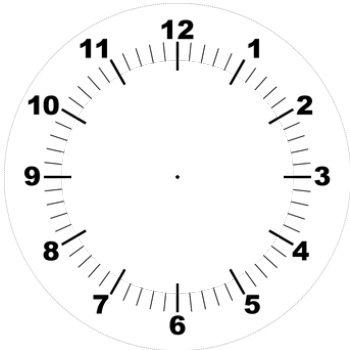

quarter to nine o'clock

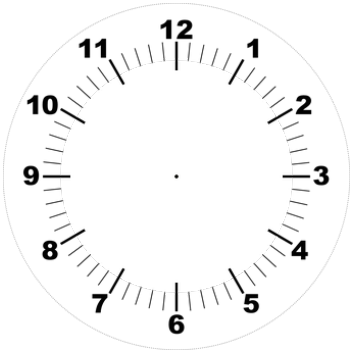

quarter to one o'clock

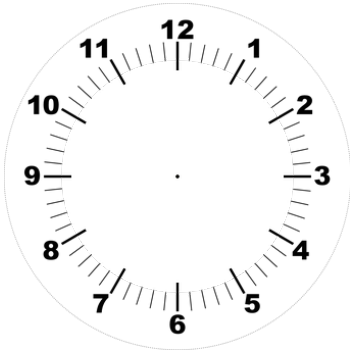

quarter past ten o'clock

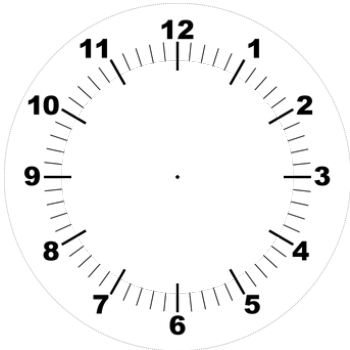

quarter to two o'clock

masterthecurriculum.co.uk

Draw hands on the clock to show the given time.

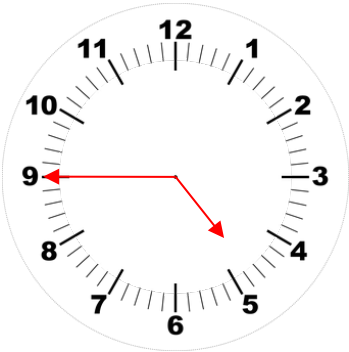

quarter to five o' clock

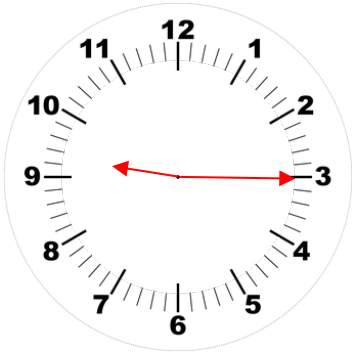

quarter past 9 o' clock

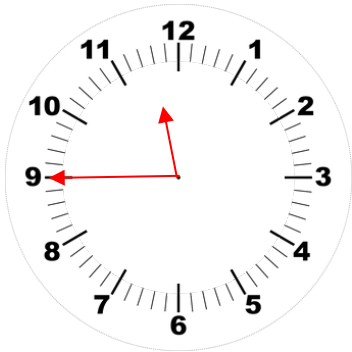

quarter to 12 o' clock

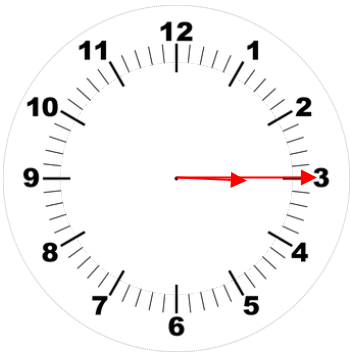

quarter past three o'clock

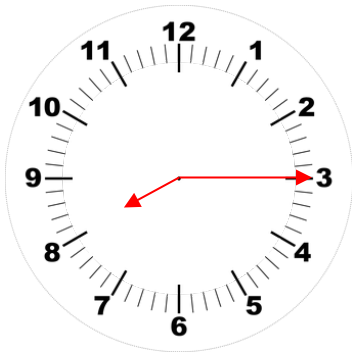

quarter past 8 o'clock

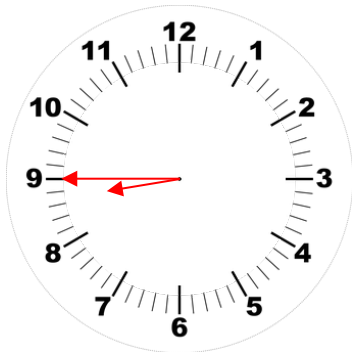

quarter to nine o'clock

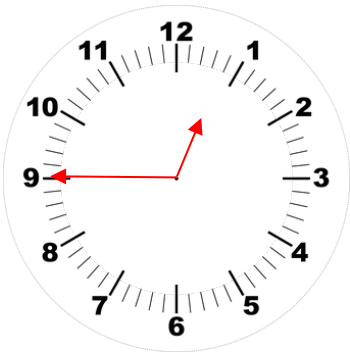

quarter to one o'clock

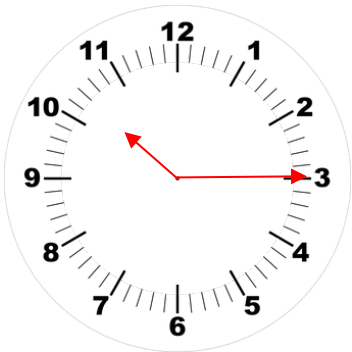

quarter past ten o'clock

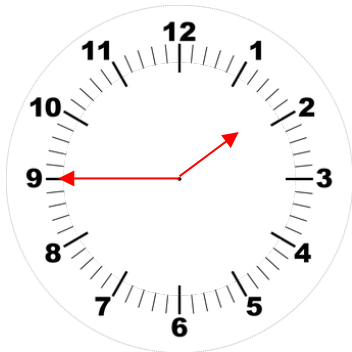

quarter to two o'clock

masterthecurriculum.co.uk

Draw hands on the clock to show the given time.

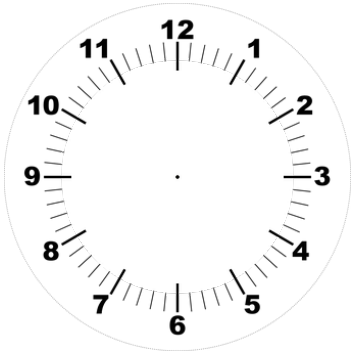

1 hour after 15 minutes to seven

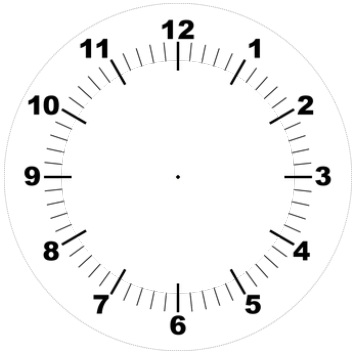

2 hours before quarter past eleven

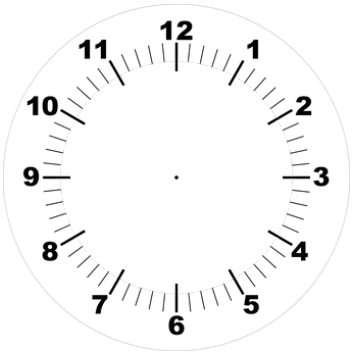

two hours before quarter to 3

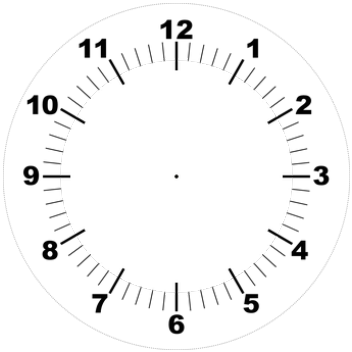

2 hours after quarter past 12

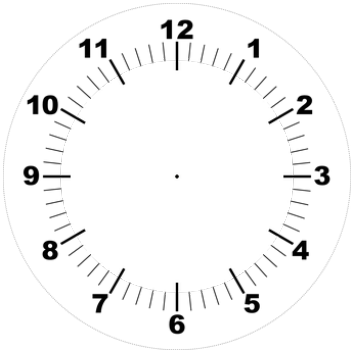

ten hours before quarter to 11

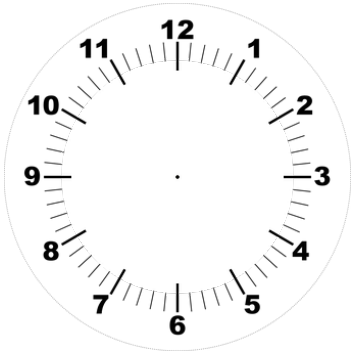

6 hours before quarter to one

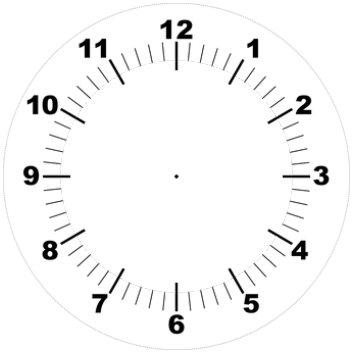

three half an hours and five quarter of an hours after quarter past eleven

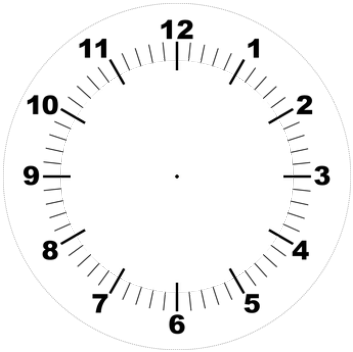

nine quarter of an hours and one half an hour before quarter to three

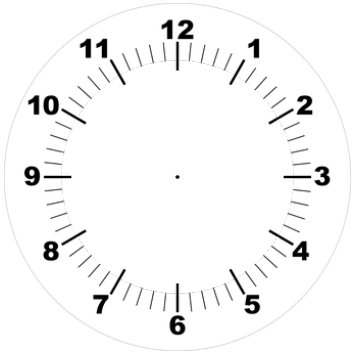

eight half an hours and one quarter of an hour after half past seven

masterthecurriculum.co.uk

Draw hands on the clock to show the given time.

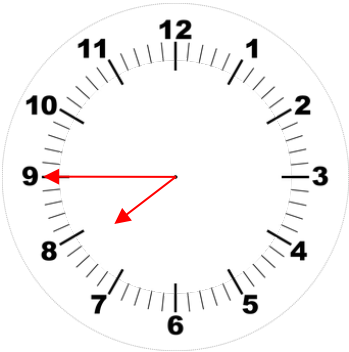

1 hour after 15 minutes to seven

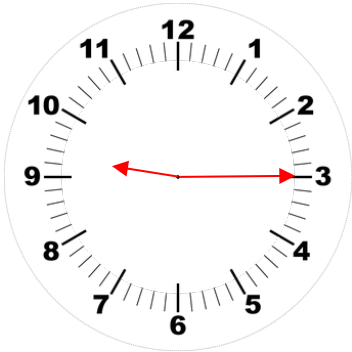

2 hours before quarter past eleven

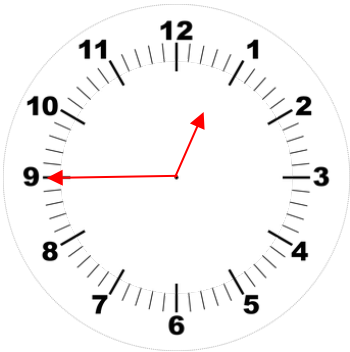

two hours before quarter to 3

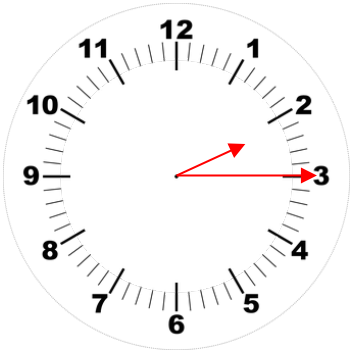

2 hours after quarter past 12

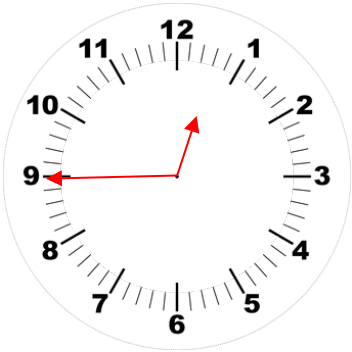

ten hours before quarter to 11

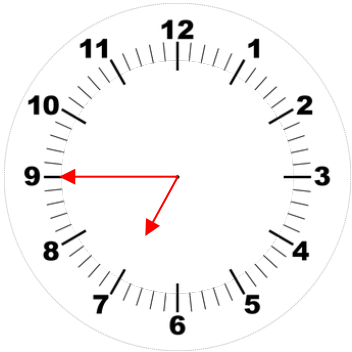

6 hours before quarter to one

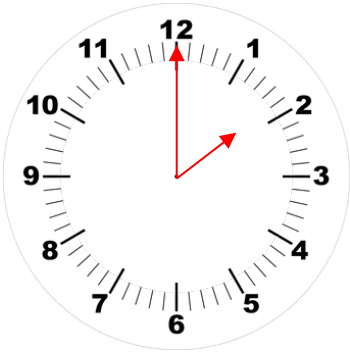

three half an hours and five quarter of an hours after quarter past eleven

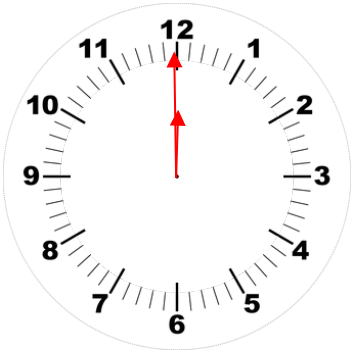

nine quarter of an hours and one half an hour before quarter to three

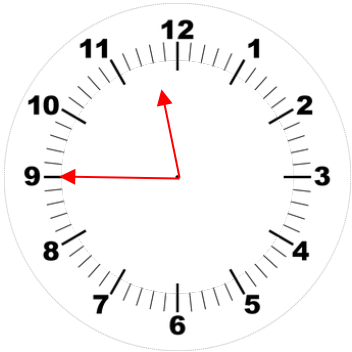

eight half an hours and one quarter of an hour after half past seven

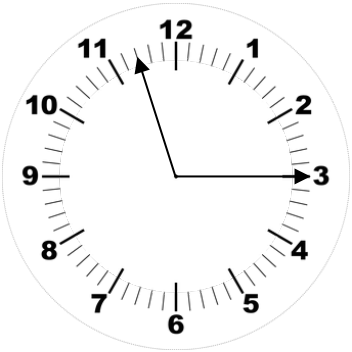

Tia has drawn hands on the clock for quarter past 11.

Can you explain the mistake she has made?

quarter past 11

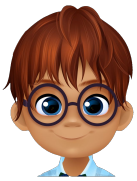

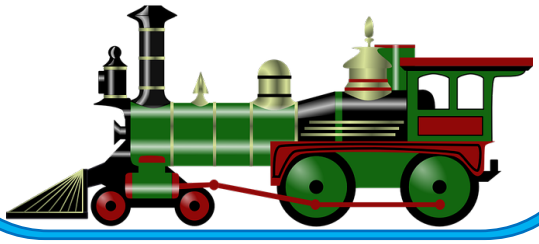

The farm train leaves from the station at quarter past and quarter to every hour.

Zach's uncle brings him to the farm at 3 o' clock. He will stay there until 6 o'clock.

What times can Zach get on the train?

Recognise quarter to and quarter past Reasoning & Problem Solving 2

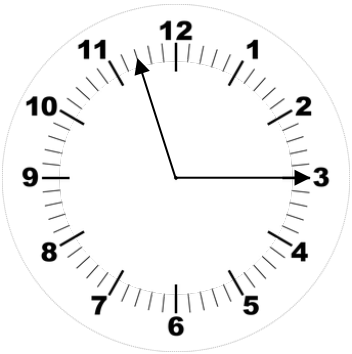

Tia has drawn hands on the clock for quarter past 11.

Can you explain the mistake she has made?

quarter past 11

The farm train leaves from the station at quarter past and quarter to every hour.

Zach's uncle brings him to the farm at 3 o' clock. He will stay there until 6 o'clock.

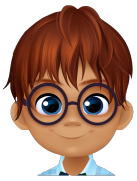

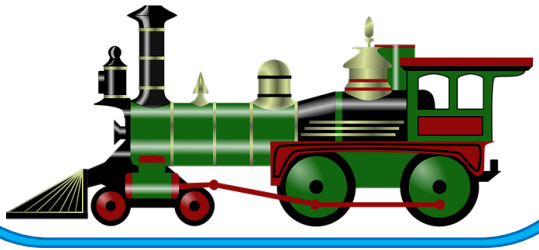

What times can Zach get on the train?

masterthecurriculum.co.uk

Answers

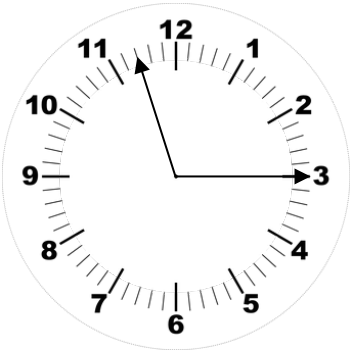

Tia has drawn hands on the clock for quarter past 11.

Can you explain the mistake she has made?

quarter past 11

The hour hand should be shorter.

The farm train leaves from the station at quarter past and quarter to every hour.

Zach's uncle brings him to the farm at 3 o' clock. He will stay there until 6 o'clock.

Quarter past 3

Quarter past 4

Quarter past 5

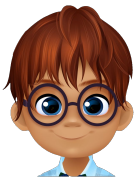

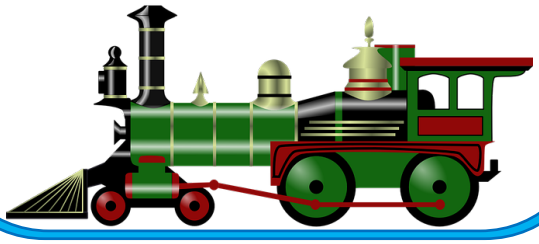

Quarter to 4

Quarter to 5

Quarter to 6

What times can Zach get on the train?

Recognise quarter to and quarter past

Answers

Reasoning & Problem Solving 2

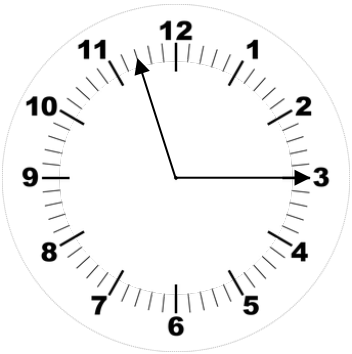

Tia has drawn hands on the clock for quarter past 11.

Can you explain the mistake she has made?

quarter past 11

The hour hand should be shorter.

The farm train leaves from the station at quarter past and quarter to every hour.

Zach's uncle brings him to the farm at 3 o' clock. He will stay there until 6 o'clock.

Quarter past 3

Quarter past 4

Quarter past 5

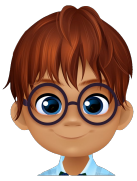

Quarter to 4

Quarter to 5

Quarter to 6

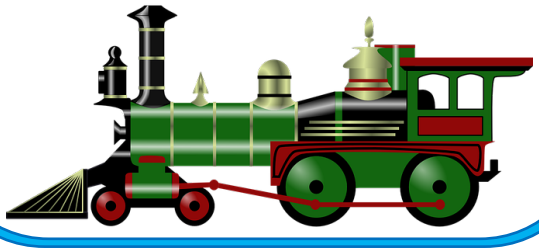

What times can Zach get on the train?

masterthecurriculum.co.uk