TELLING THE TIME TO 1 MINUTE SHEET 2

Write the correct time underneath each clock.

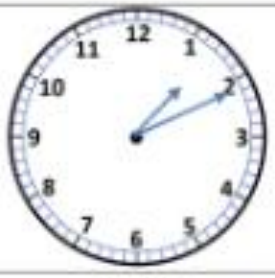	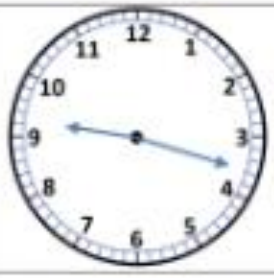	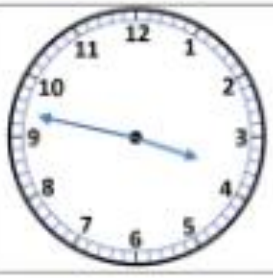	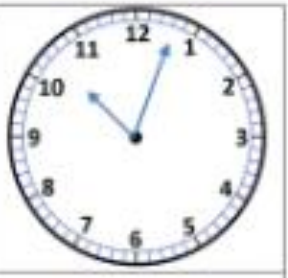
1:11			
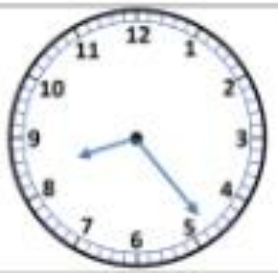	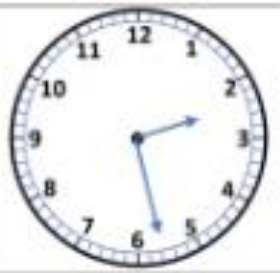	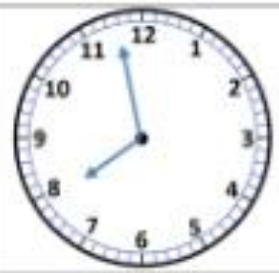	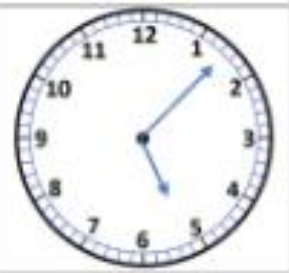
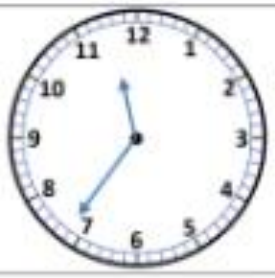	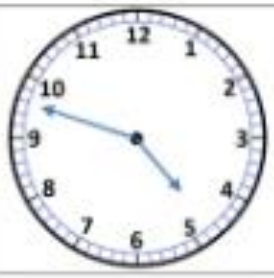	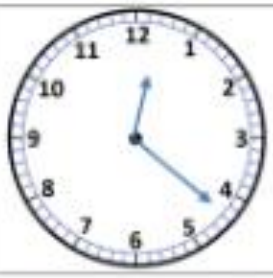	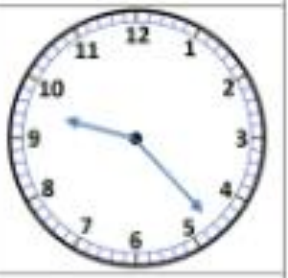
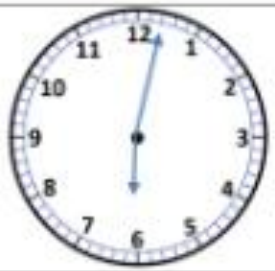	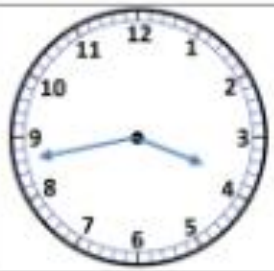	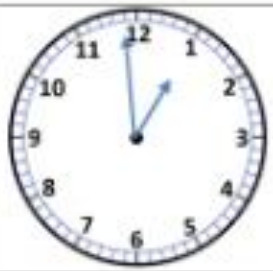	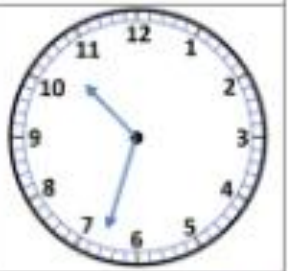

TELLING THE TIME TO 1 MINUTE SHEET 2 ANSWERS

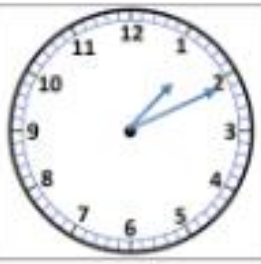	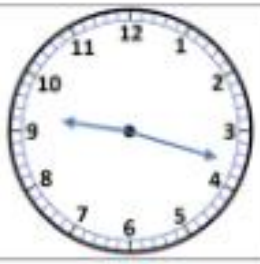	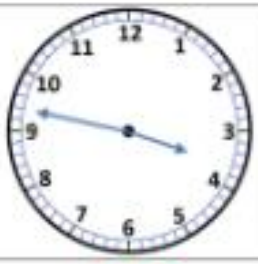	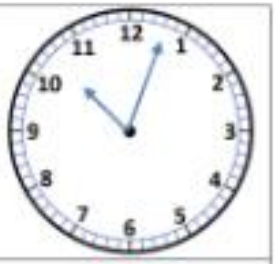
1:11	9:18	3:47	10:03
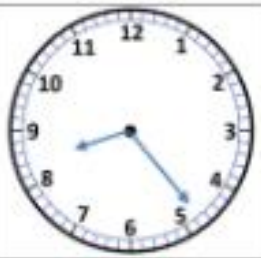	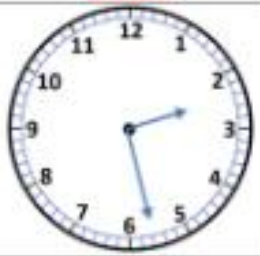	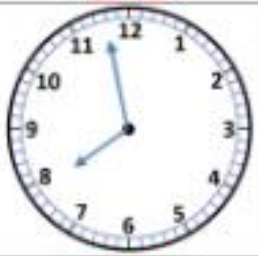	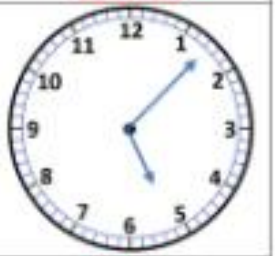
8:24	2:28	7:58	5:07
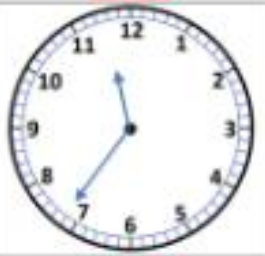	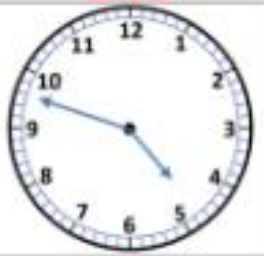	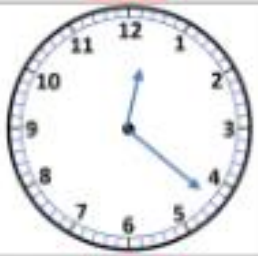	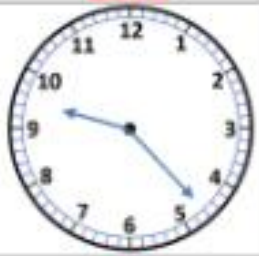
11:36	4:48	12:22	9:23
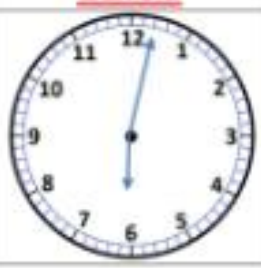	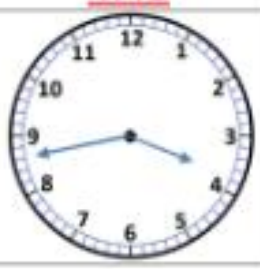	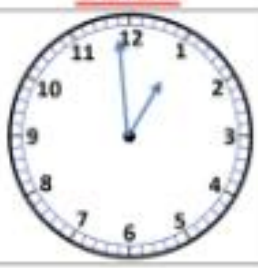	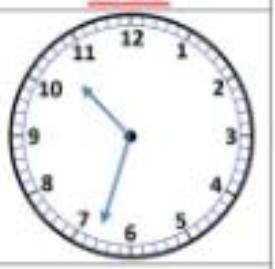
6:02	3:43	12:59	10:33