Name _____ Date_____

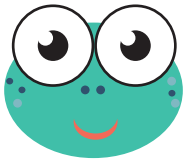

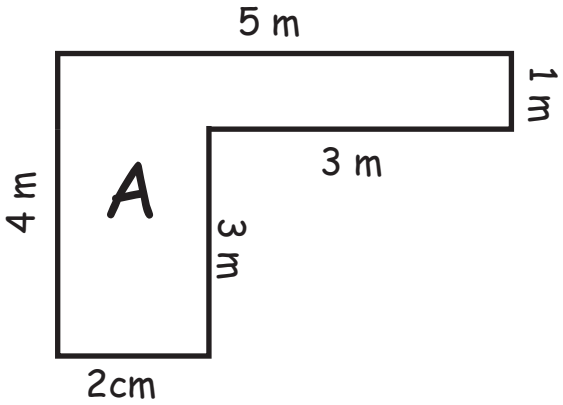

Can you help me find which room has the longest perimeter and the largest area? Write your answer below.

Perimeter _____

Area _____

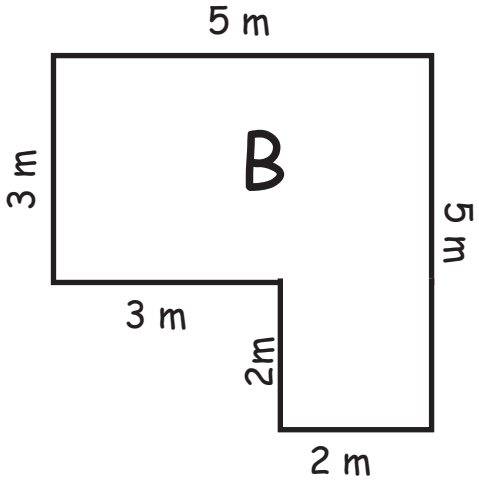

Perimeter _____

Area _____

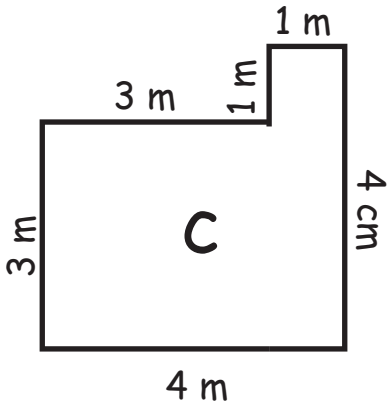

Perimeter _____

Area _____

Room _____ has the longest perimeter.

Room _____ has the largest area.

Name _____ Date_____

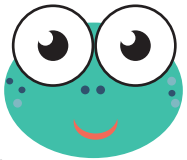

MA

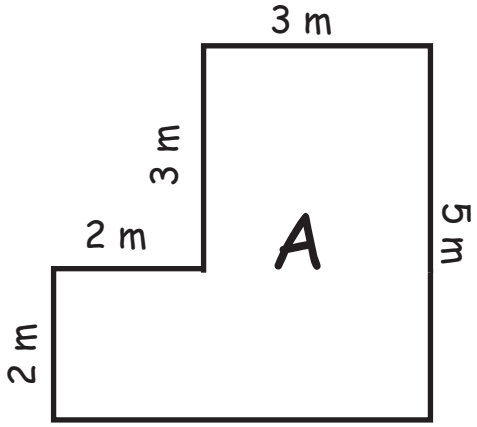

Can you help me find which room has the longest perimeter and the largest area? Write your answer below.

Perimeter _____

Area _____

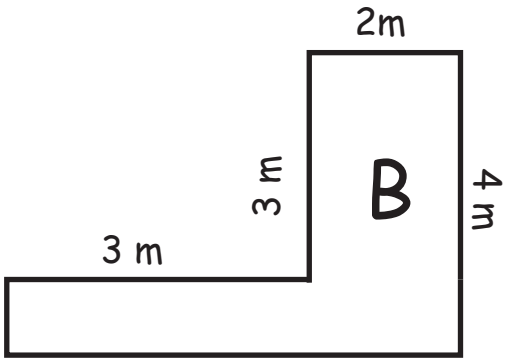

Perimeter _____

Area _____

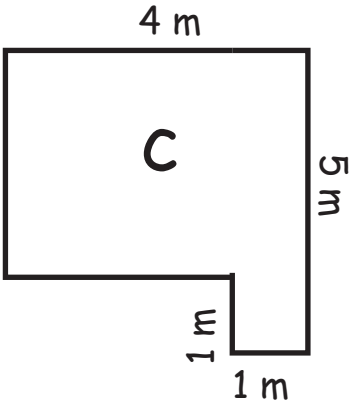

Perimeter _____

Area _____

Room _____ has the longest perimeter.

Room _____ has the largest area.

Name _____ Date_____

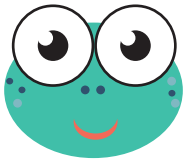

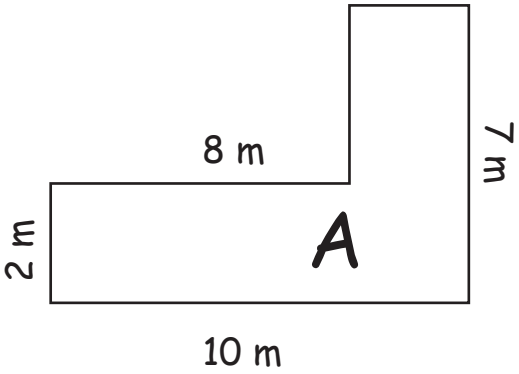

Can you help me find which room has the longest perimeter and the largest area? Write your answer below.

Perimeter _____

Area _____

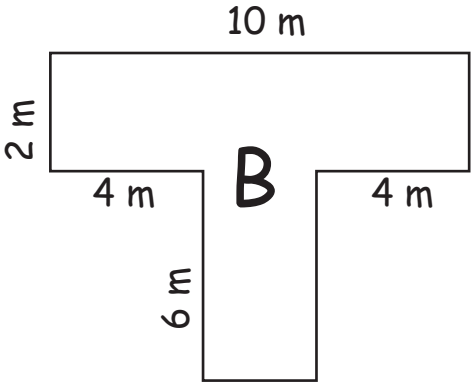

Perimeter _____

Area _____

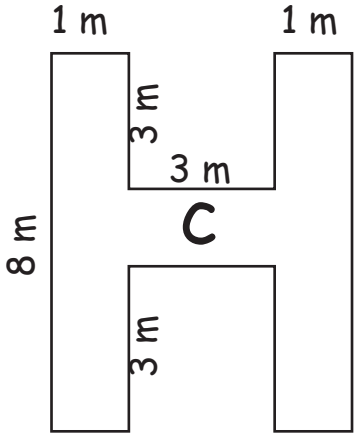

Perimeter _____

Area _____

Room _____ has the longest perimeter.

Room _____ has the largest area.