Starter

9 out of the 10 fruits and vegetables we eat come from abroad.

What is the problem with this?

https://www.youtube.com/watch?v=9Opt06QF9WY

Play Your **Cards Right?**

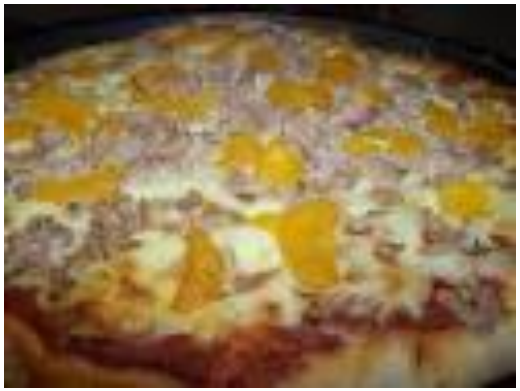

On your table you have the ingredients to make a pizza.

Sort the ingredient cards into which has travelled the furthest to Britain.
The furthest food should be on the left.

Tuna

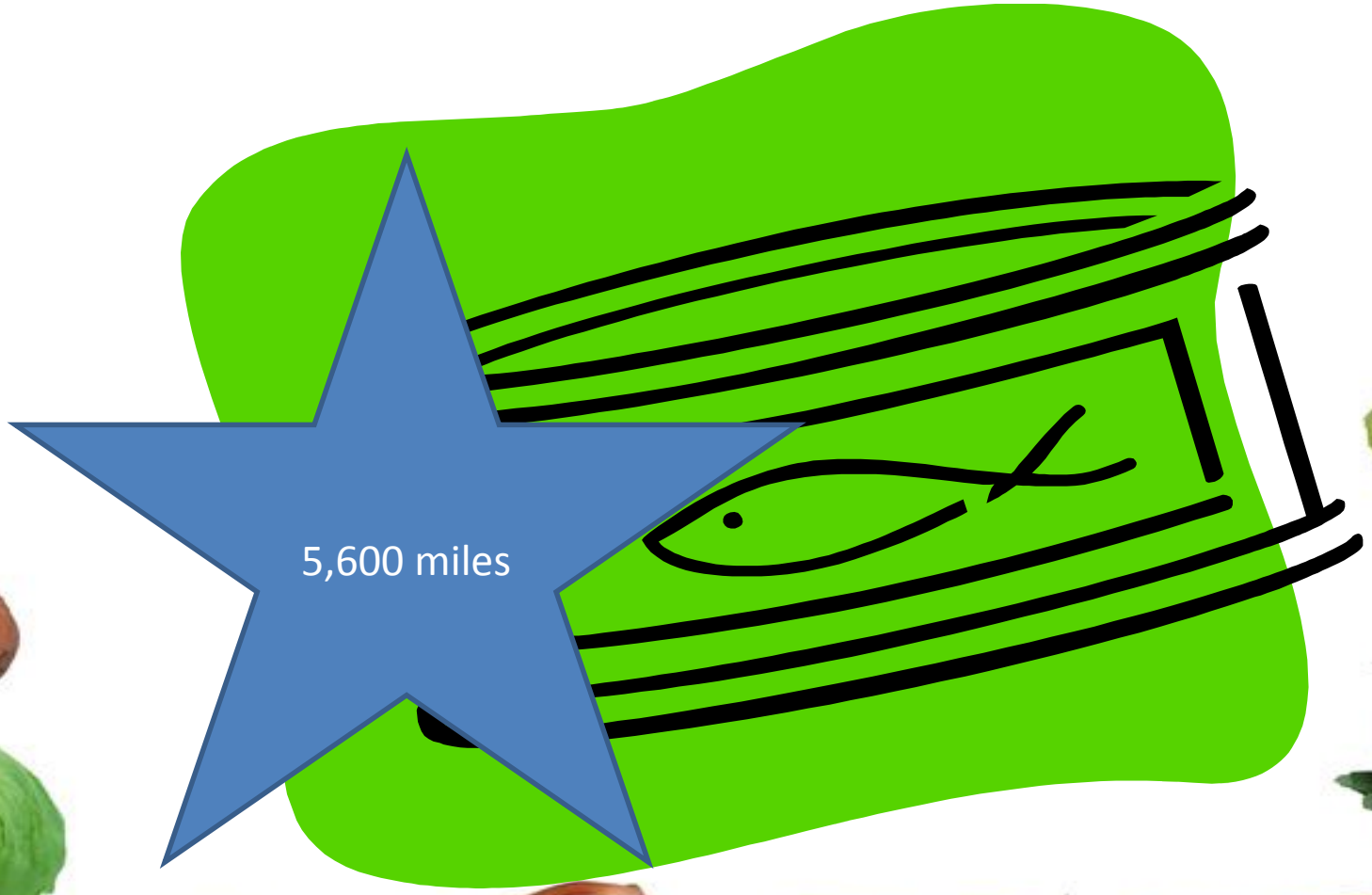

Flour

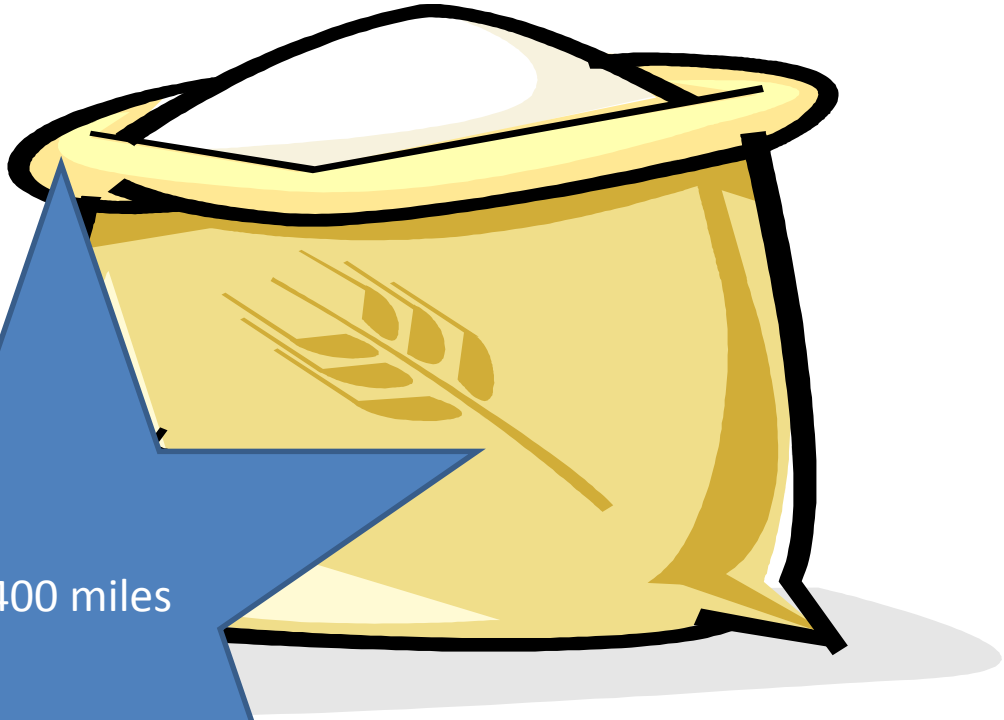

5,400 miles

Black Pepper

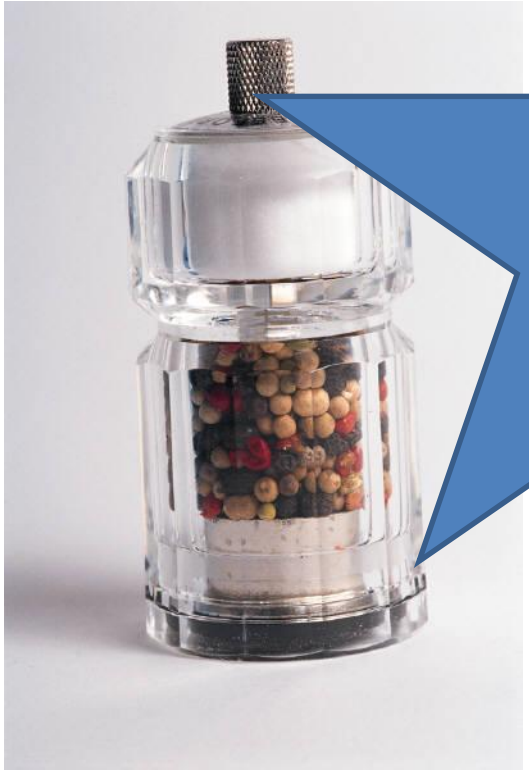

5,000 miles

Pineapple

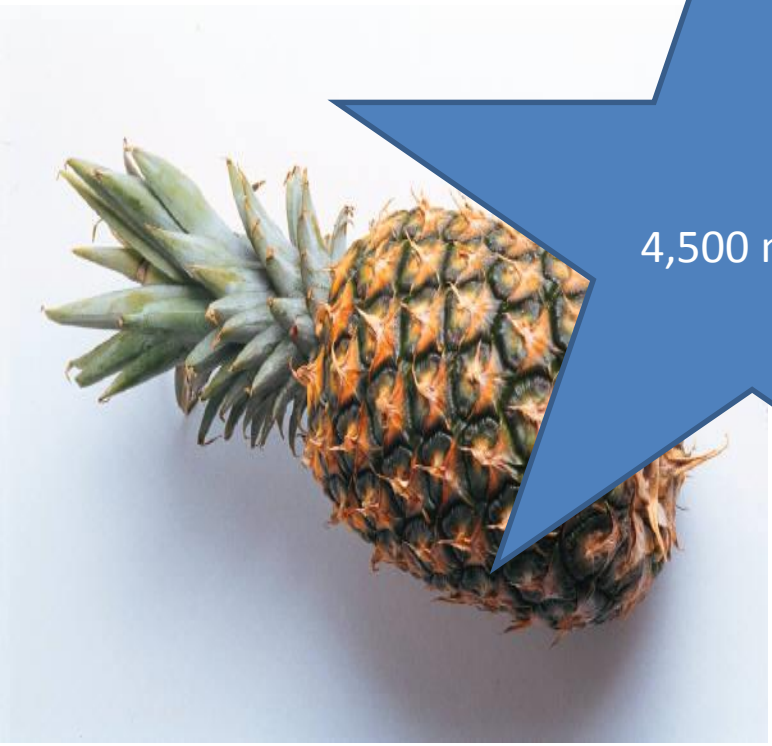

4,500 miles

Mozzarella

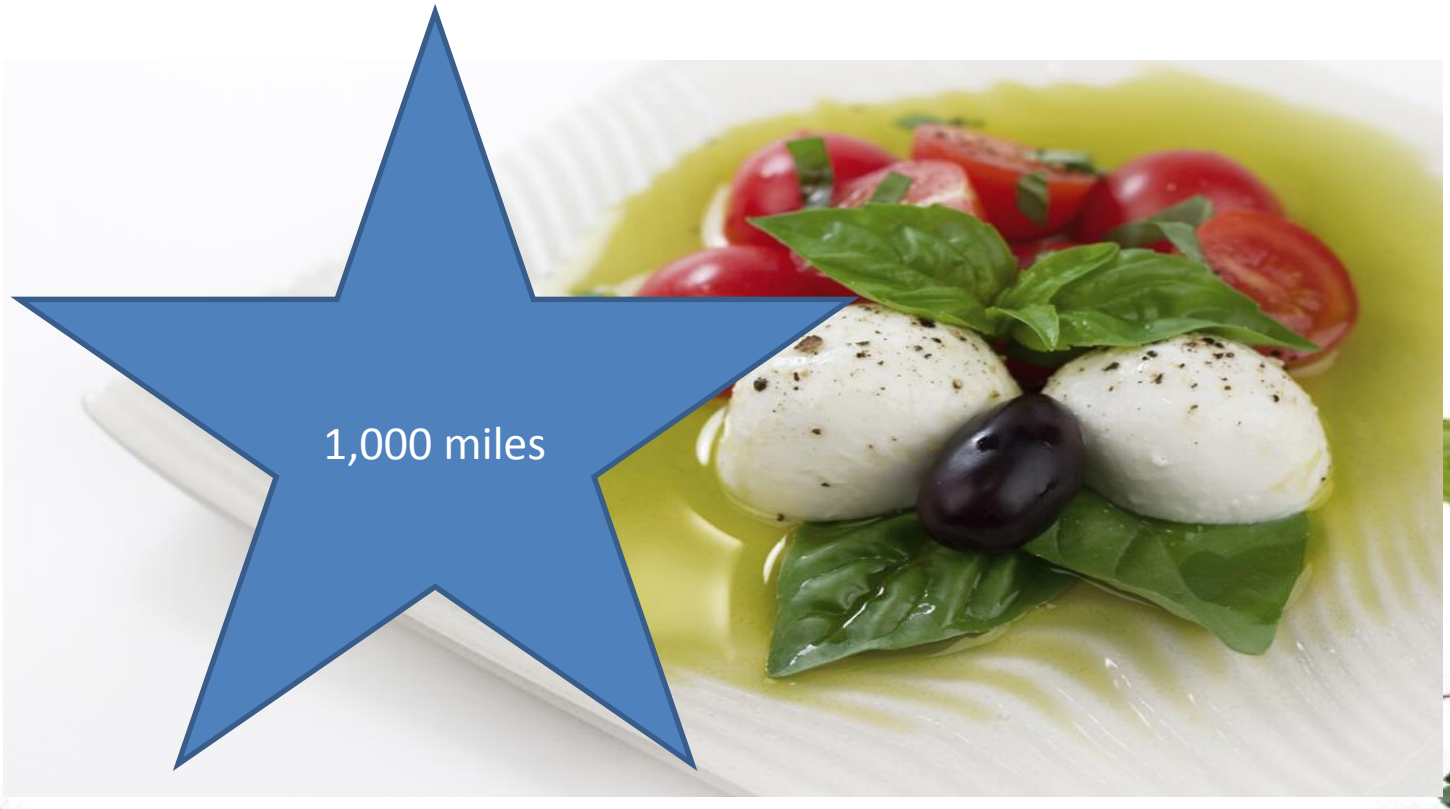

Tomatoes

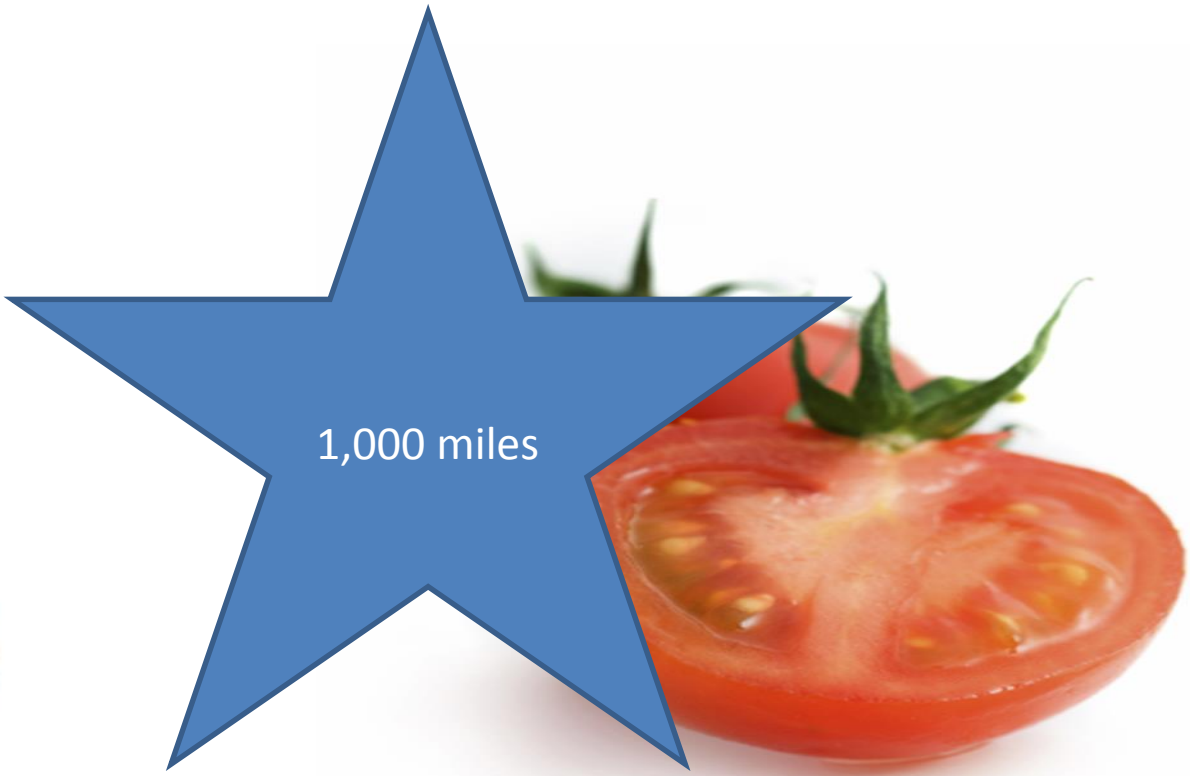

Peppers

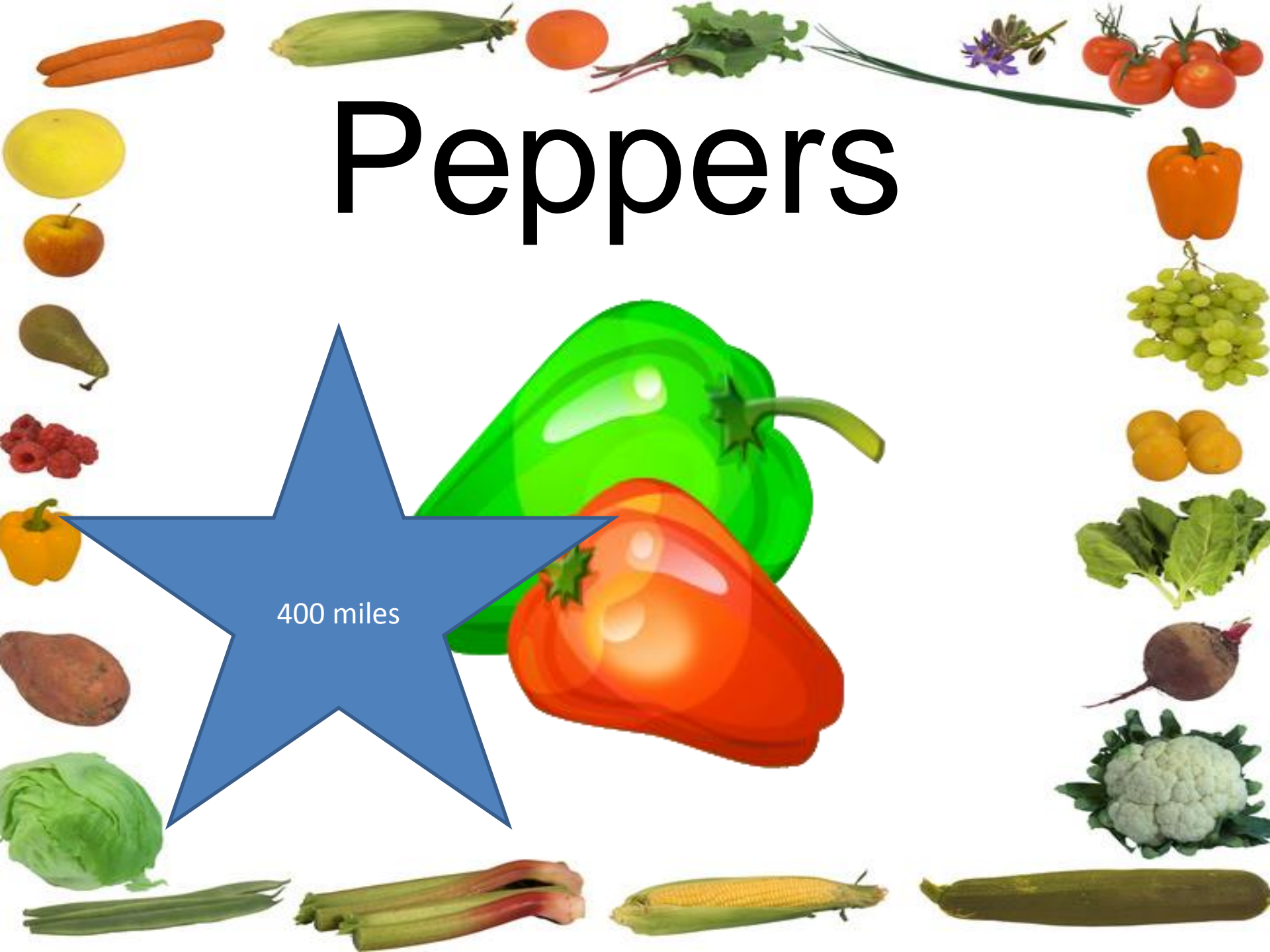

Mushrooms

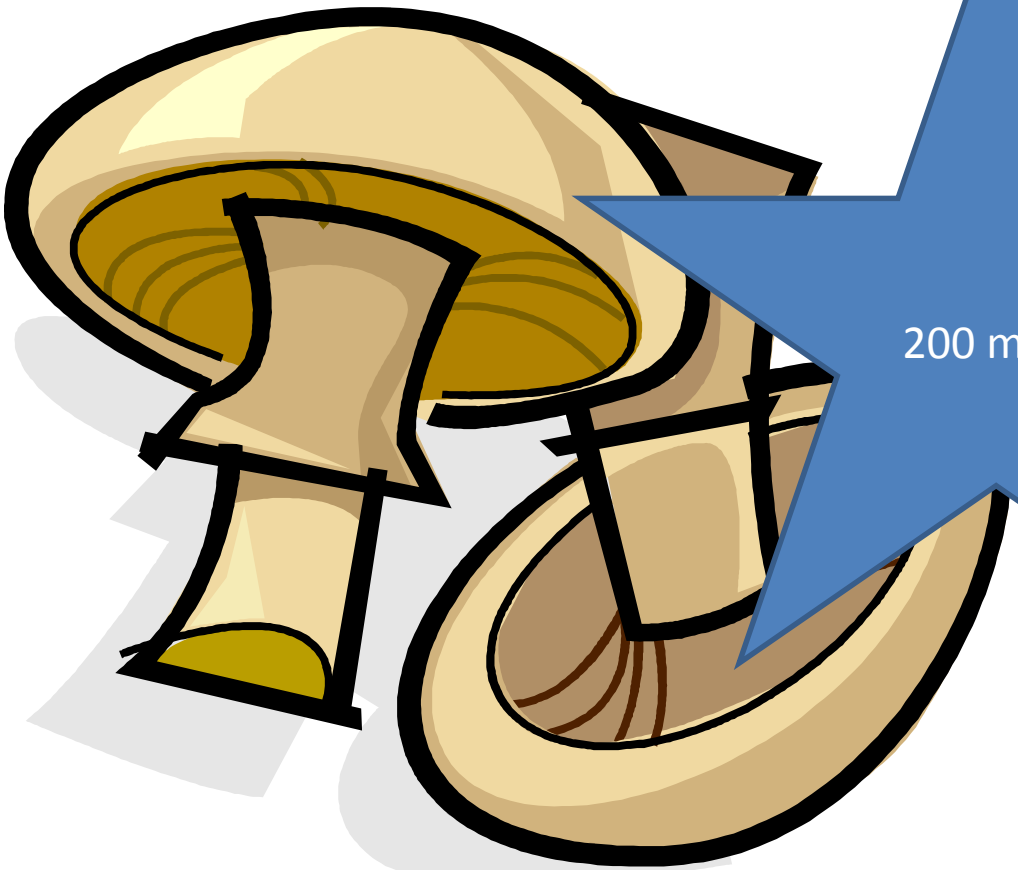

200 miles

Total distance travelled

An incredible.....
23,100 miles

Place the fruit and vegetables on the map – which country are they from?

Split your A3 paper in half list

On one half, list the benefits of having foods transported from around the world.

On the other half, list the disadvantages.