Name: _____

Date:

LO: To be able to recognise and use whole, half and quarter turns, both clockwise and anti-clockwise.

SC:I can turn a quarter/half/whole turn in a clock-wise and anti-clockwise direction.

Start with…	Do a…	And it looks like this…
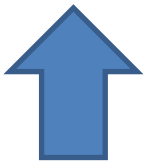	Quarter turn clockwise 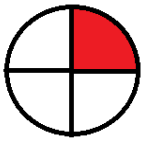	
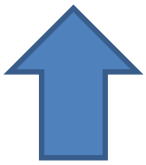	Half turn anticlockwise 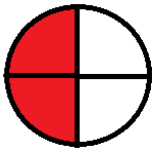	
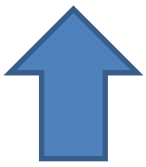	Full turn clockwise 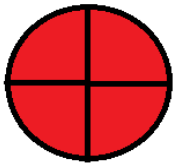	
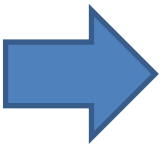	Quarter turn anticlockwise 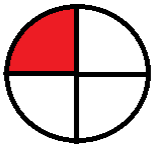	
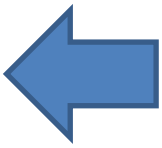	Half turn clockwise 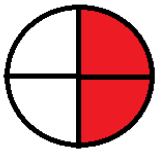	
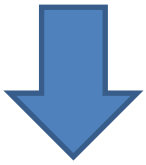	Quarter turn anticlockwise 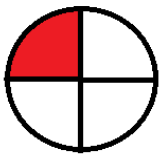	