Telling the Time

Write down the time each clock is showing on the line underneath.

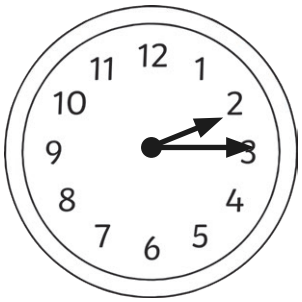

_____

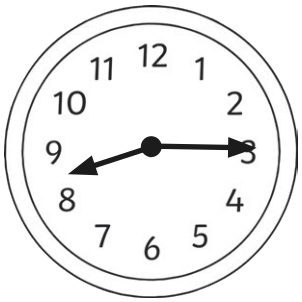

_____

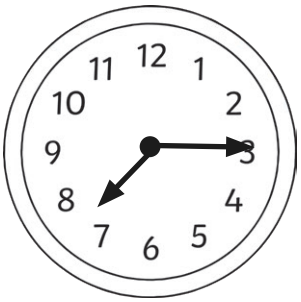

_____

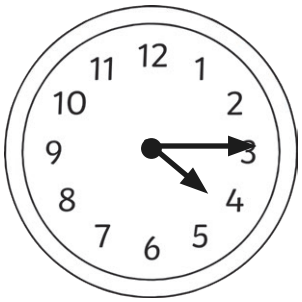

_____

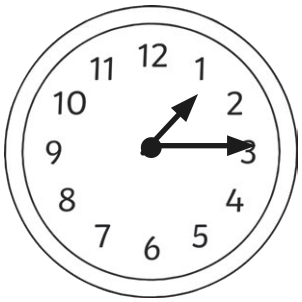

_____

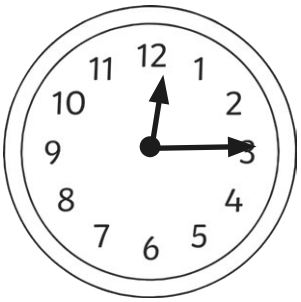

_____

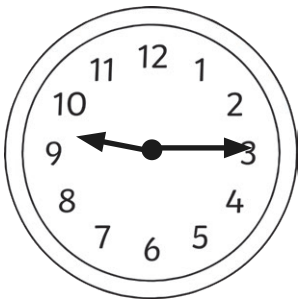

_____

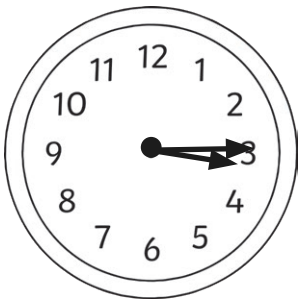

_____

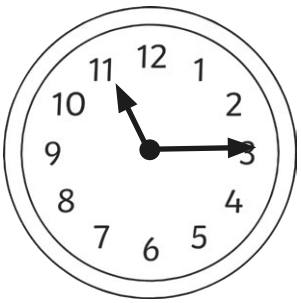

_____

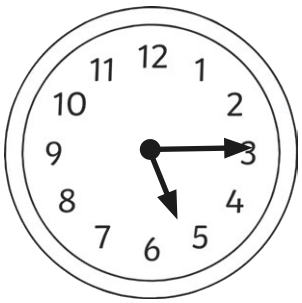

_____

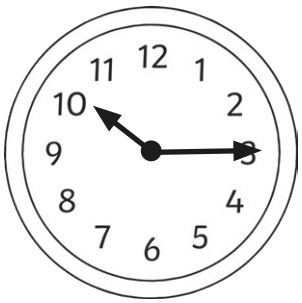

_____

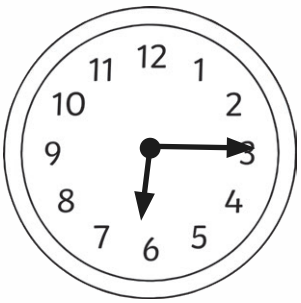

_____

Telling the Time **Answers**

Write down the time each clock is showing on the line underneath.

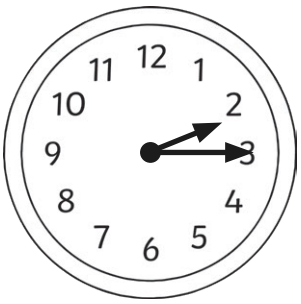 quarter past 2	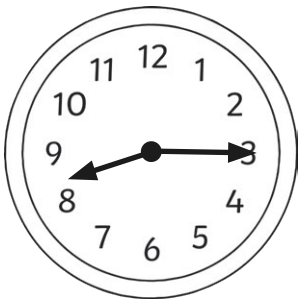 quarter past 8	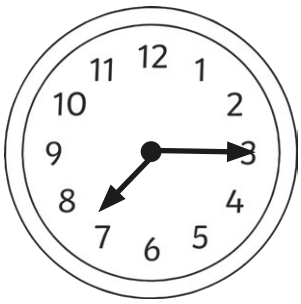 quarter past 7
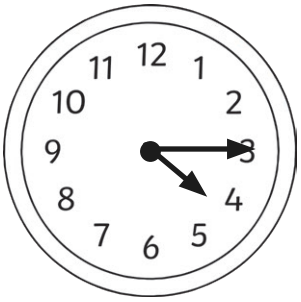 quarter past 4	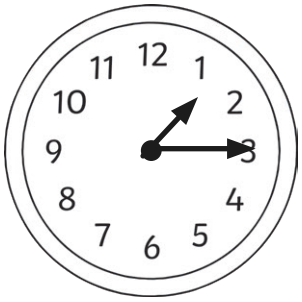 quarter past 1	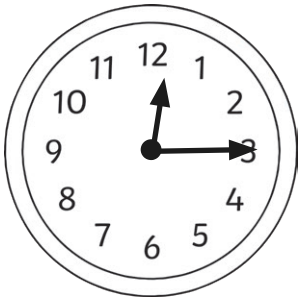 quarter past 12
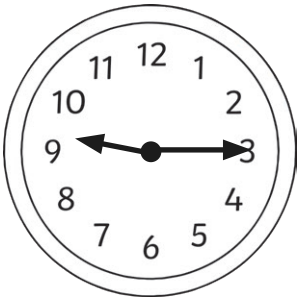 quarter past 9	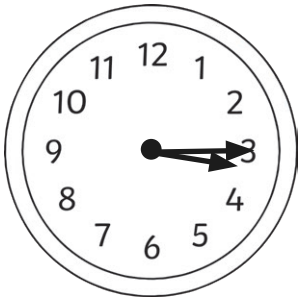 quarter past 3	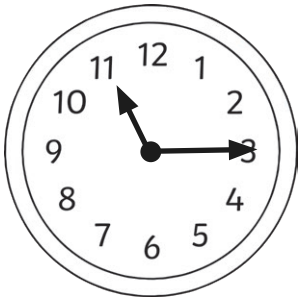 quarter past 11
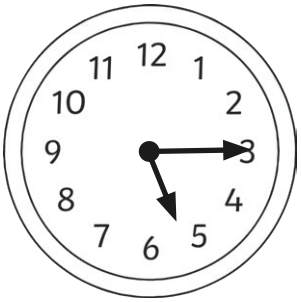 quarter past 5	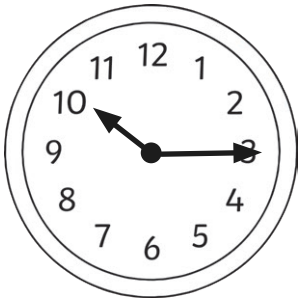 quarter past 10	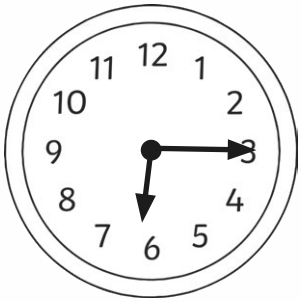 quarter past 6