Date:

LO: To tell the time using half past

- I know that when it is half past the hour the long hand points to 6.
- I know that when it is half past the hour the short hand is half way between that hour and the next one.
- I can write the correct half past time for each clock
- I can draw the hands to show the correct half past time
- I can match the correct time to the clocks

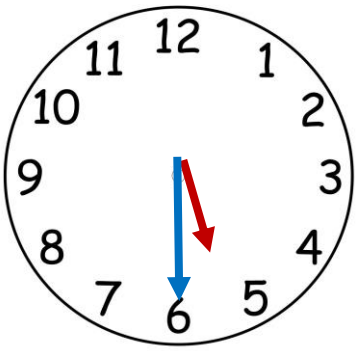

Half past ____

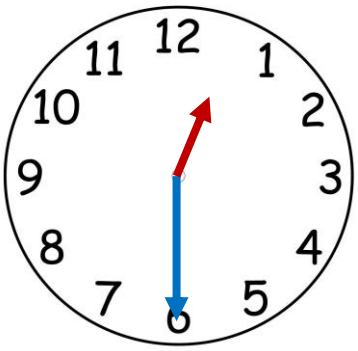

Half past ___

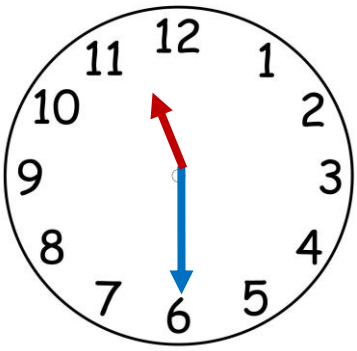

Half past ____

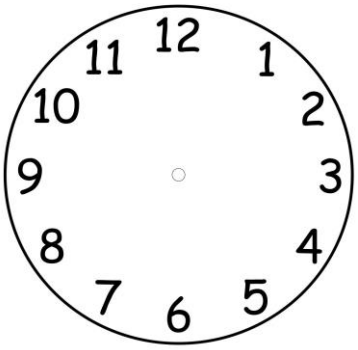

Half past 7

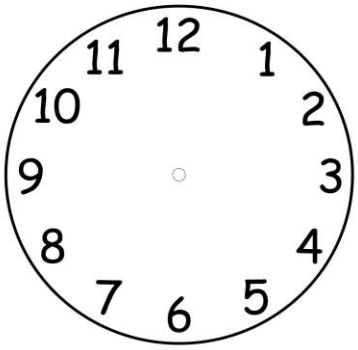

Half past 2

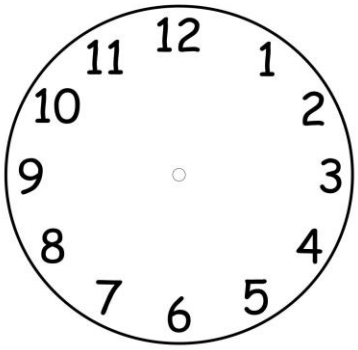

Half past 9

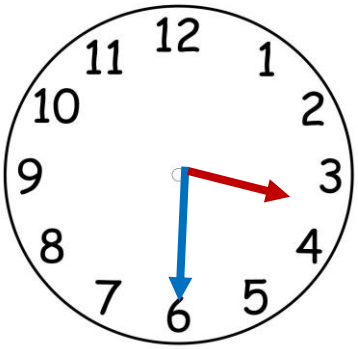

Half past ____

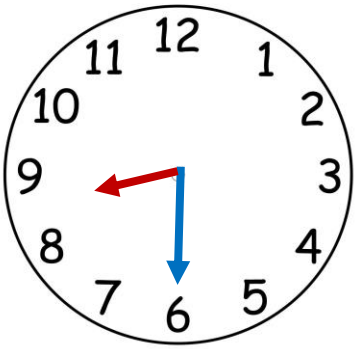

Half past ____

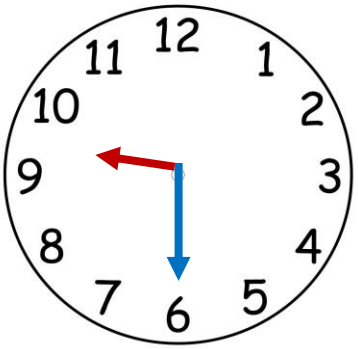

Half past ____

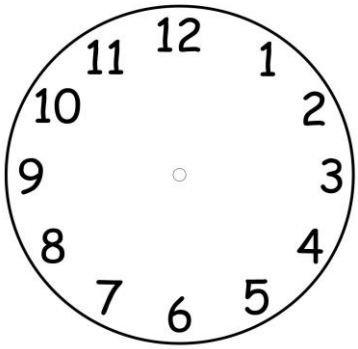

Half past 1

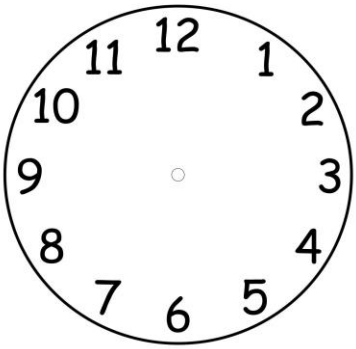

Half past 4

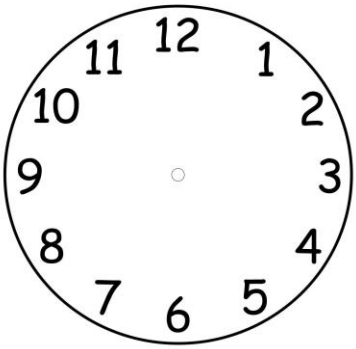

Half past 11

Match the times to the correct clocks:

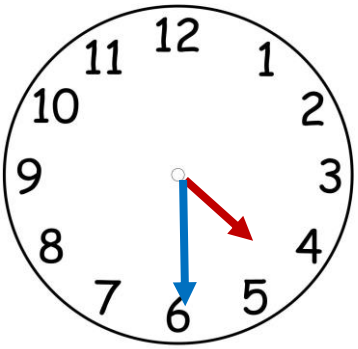

Half past 5

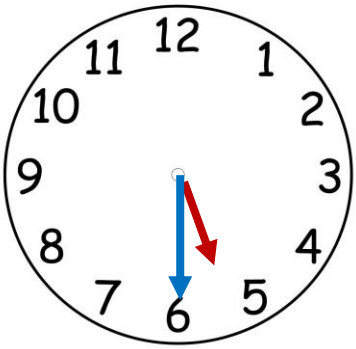

Half past 6

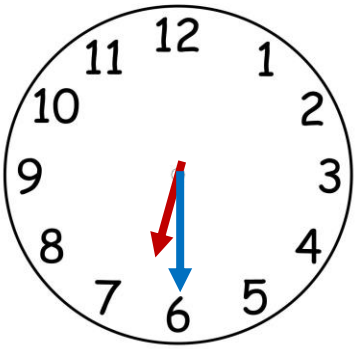

Half past 4

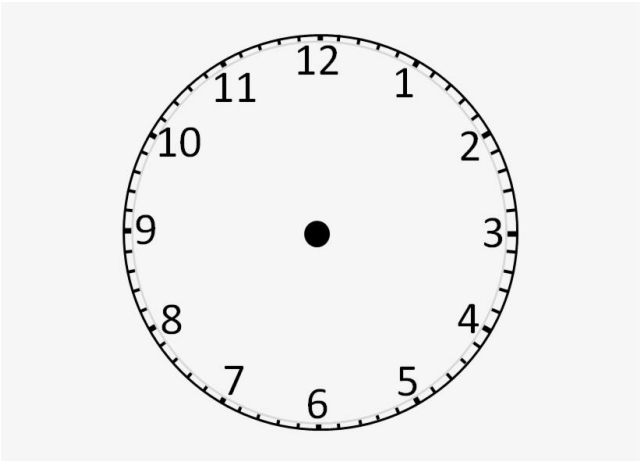

Challenge: If it is half past 9, draw what time it will be in **one hour:**